Броење и запишување броеви

1 Заокружи колку предмети се избројал/а.

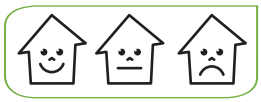

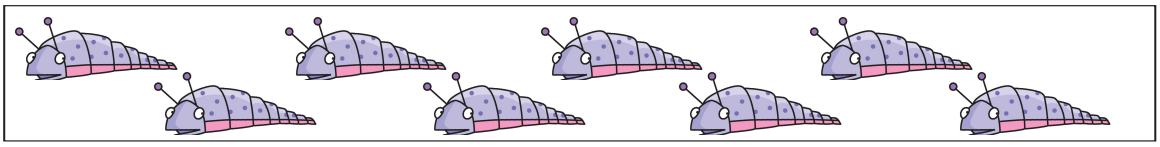

9 7 8

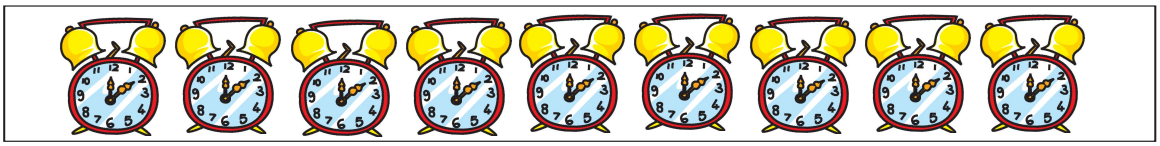

9 7 8

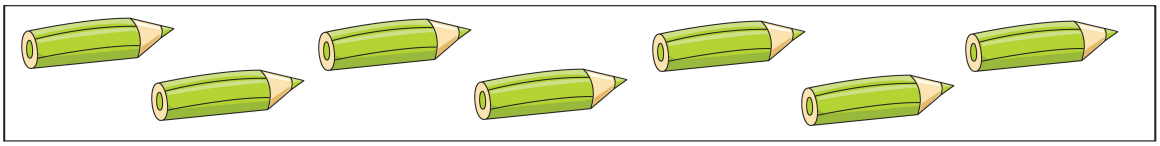

9 7 8

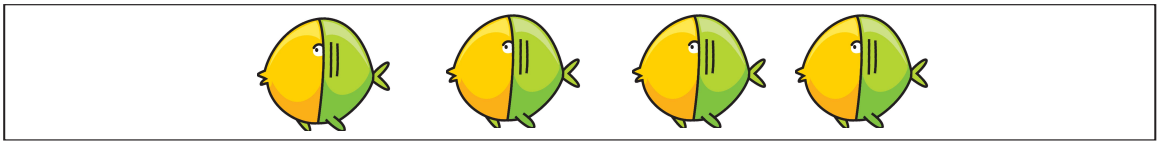

11 7 4

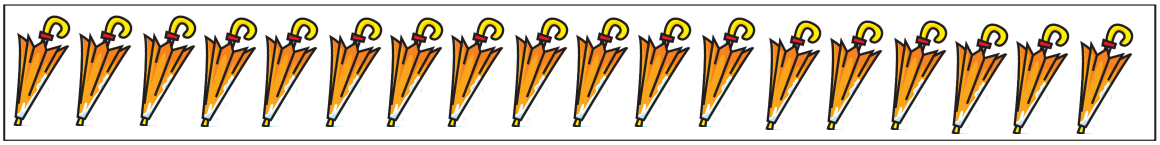

11 19 18

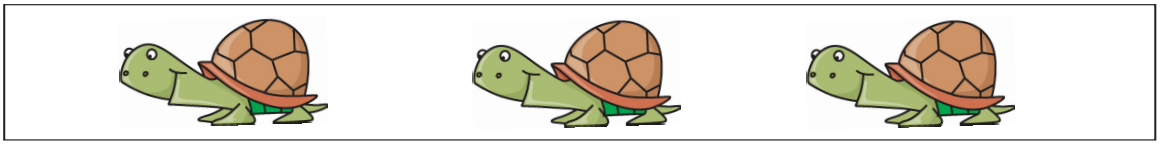

3 5 6

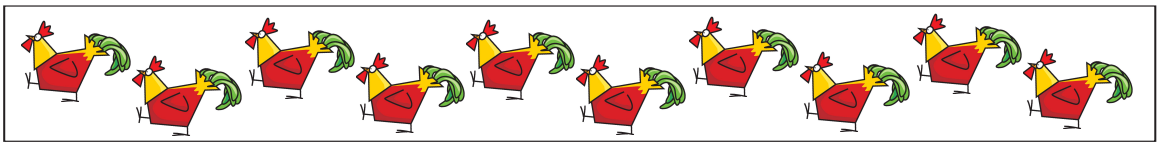

10 13 12

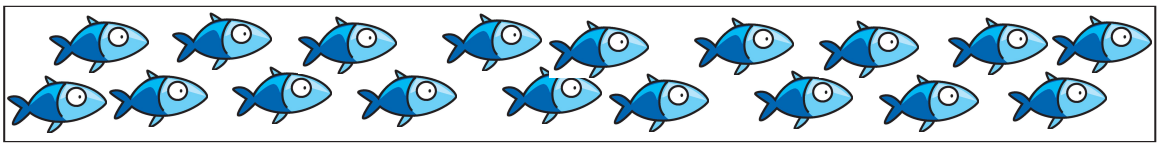

19 17 18

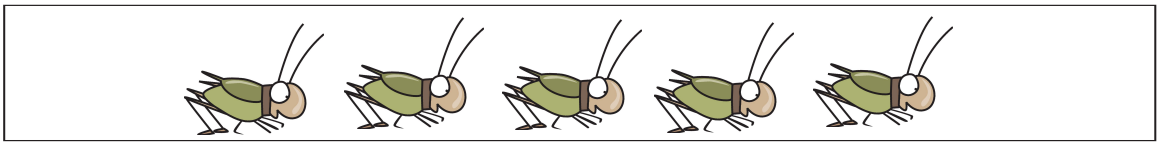

4 7 5

Презиме и име: